Make patterns with 3D shapes

1 Draw the next shape in each pattern.

a)

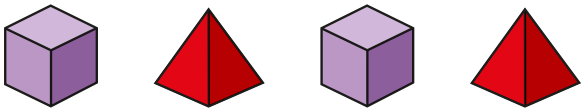

b)

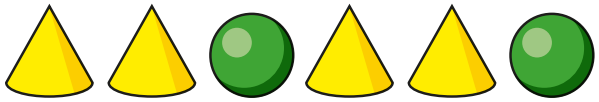

c)

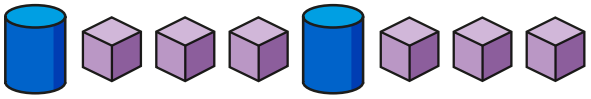

d)

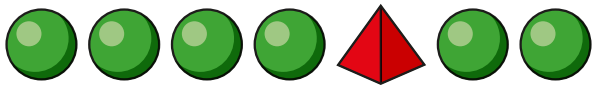

e)

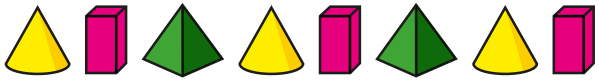

2

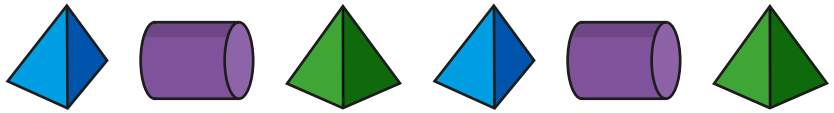

What is the name of the 3rd shape in the pattern?

3

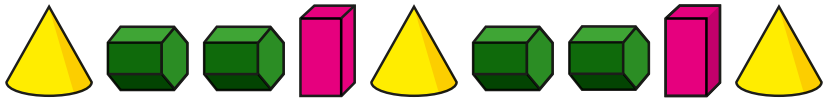

Here is a pattern made with 3D shapes.

a) Write the name of the 4th shape in the pattern.

b) What would the 13th shape in the pattern be?

4 Which row shows the pattern?

a) cube, sphere, cone, cube, sphere, cone

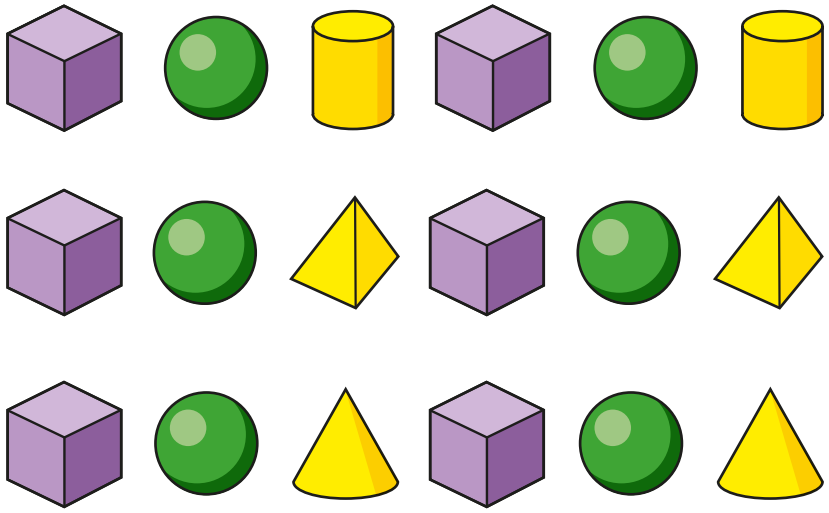

© White Rose Maths 2019

3

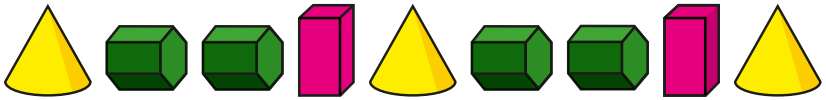

Here is a pattern made with 3D shapes.

a) Write the name of the 4th shape in the pattern.

b) What would the 13th shape in the pattern be?

4 Which row shows the pattern?

a) cube, sphere, cone, cube, sphere, cone

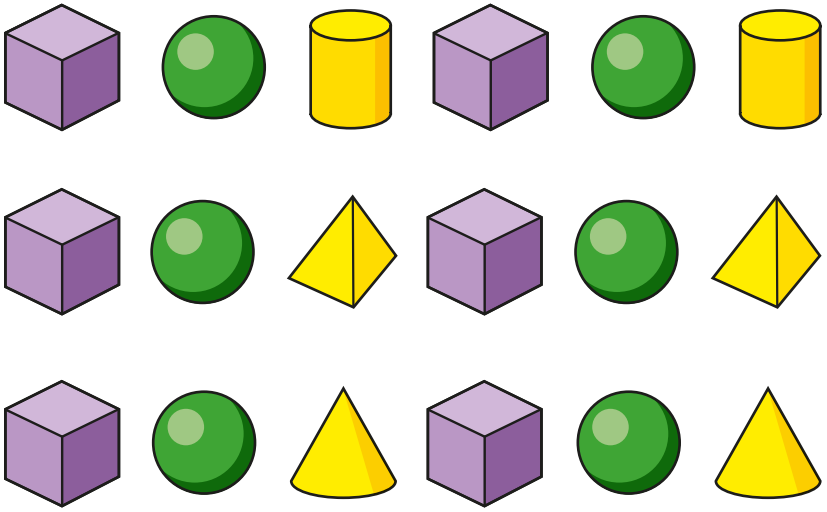

b) cylinder, pyramid, pyramid, cylinder, pyramid, pyramid

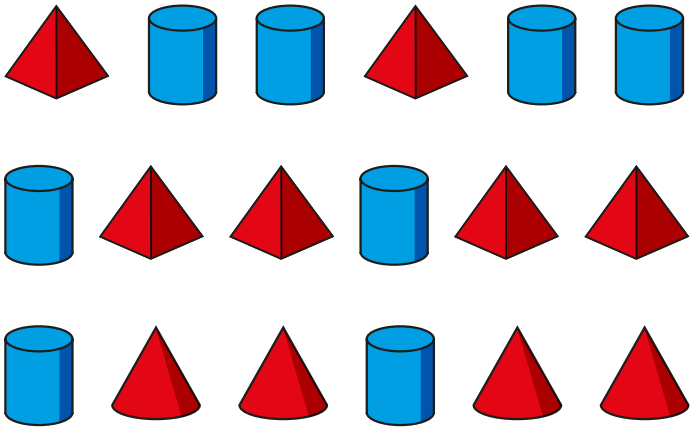

5

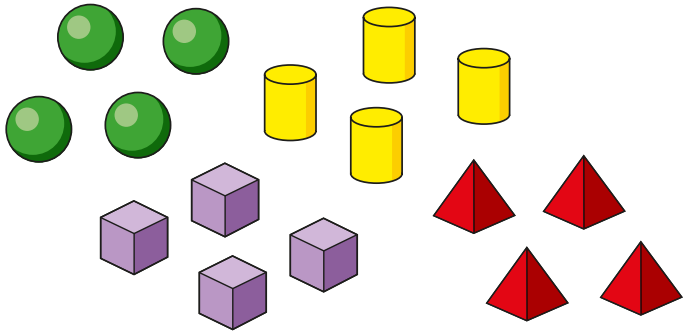

Eva is making a pattern using these shapes.

a) What pattern could Eva make?

b) Can you arrange Eva's shapes to make a symmetrical pattern?

c) Compare answers with a partner.

© White Rose Maths 2019