Make Doubles

1 a) Complete the table by typing your answers in the boxes.

	Addition	Double
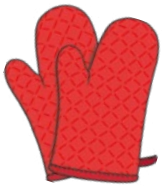	1 + 1 = ☐	Double 1 is ☐.
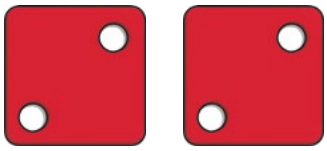	☐ + ☐ = ☐	Double ☐ is ☐.
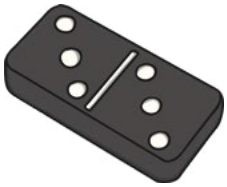	☐ + ☐ = ☐	Double ☐ is ☐.
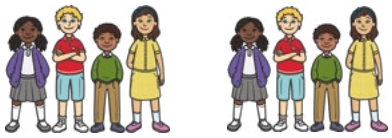	☐ + ☐ = ☐	Double ☐ is ☐.
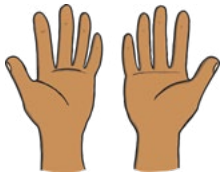	☐ + ☐ = ☐	Double ☐ is ☐.

b) What patterns do you notice? Type your answer in the box.

visit twinkl.com

Click Here for Support with using Interactive PDFs

c) What would come in the next row of the table? Type your answer in the box.

2 Tick the box next to the representations that show double.

a) 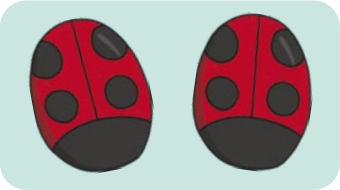

c) 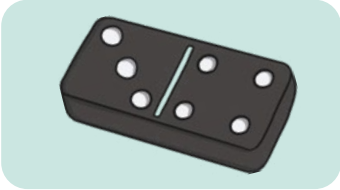

b) 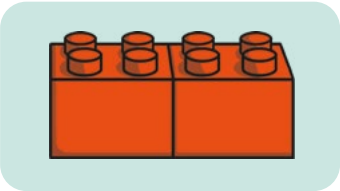

d) 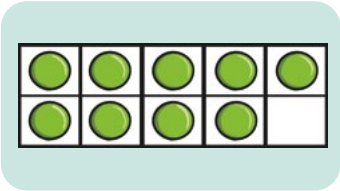

3

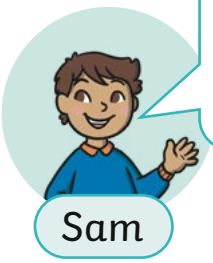

The sunflower has double the number of leaves that it had last year.

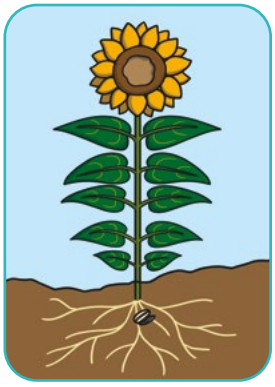

Last year, it only had 5 leaves.

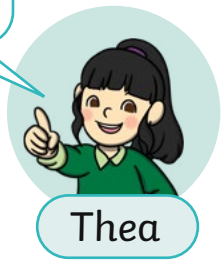

a) Is Thea correct? Select your answer from the drop-down menu.

b) Explain your answer by typing in the box.

visit twinkl.com

Click Here for Support with using Interactive PDFs